Practice Worksheet for Lesson 11-1 Name:

Mailbox #:

Find the area and perimeter of each (be sure to label your answers).

1) A rectangle with base 5 ft and height 12 ft.

2) A square with sides of 7 m.

3) A square whose diagonal is 10 cm.

4)

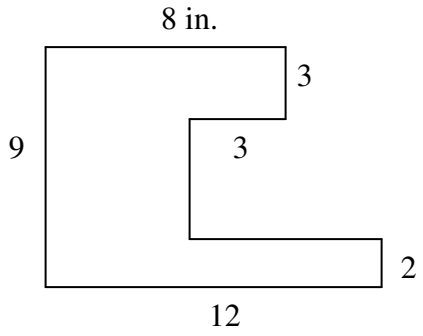

5)

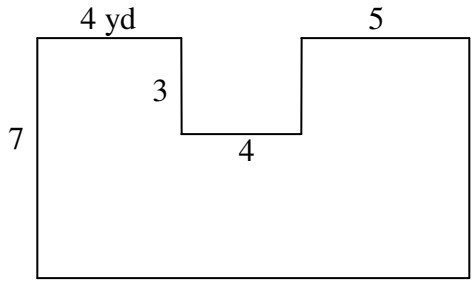

6)

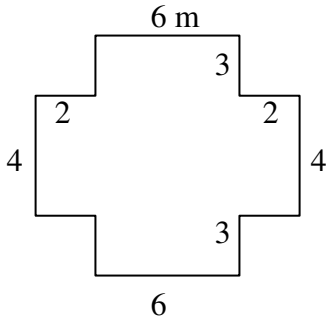

7)

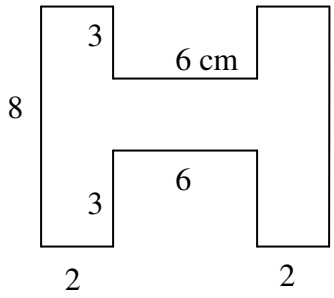