Practice Worksheet for Lesson 9-7

Name:

Mailbox #:

Solve for x

1)

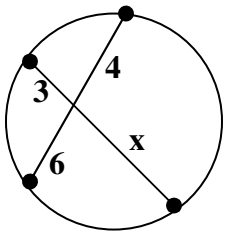

2)

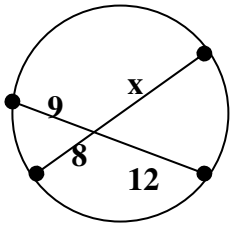

3)

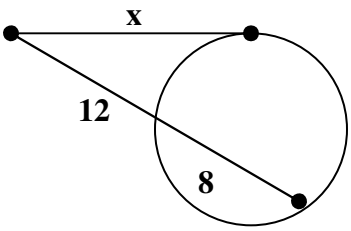

4)

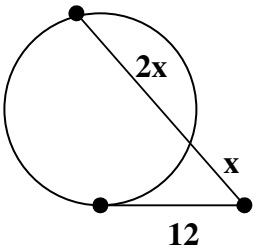

5)

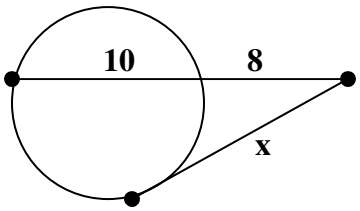

6)

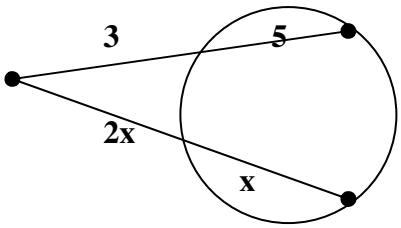

7)

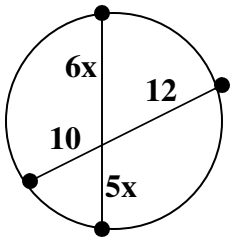

8)

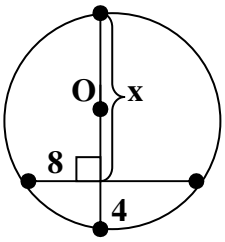

given that O is the center

9)

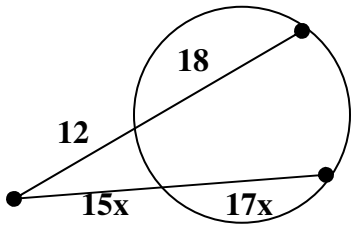

10)

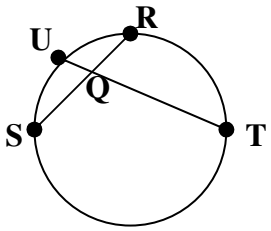

If RS = 17, TQ = 18, and QU = 4, find RQ

11)

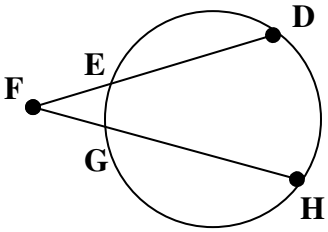

If HG = 8, GF = 7, and DF = 21, find EF

12)

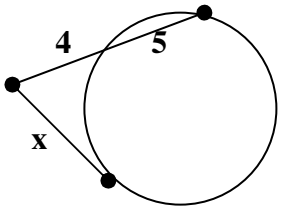

13)

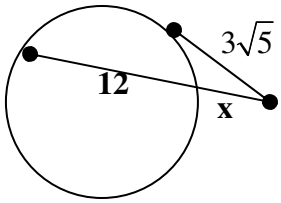

14)

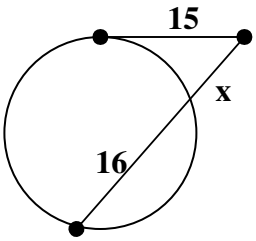

15)

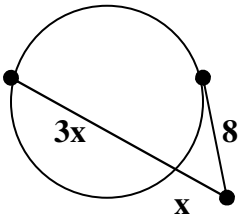

16)

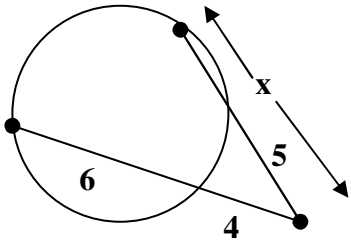